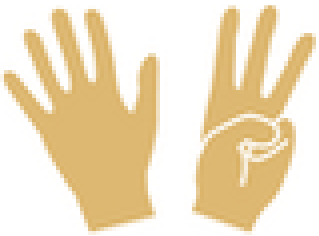

BROJ: 8

Izbroji koliko ima zvijezda.

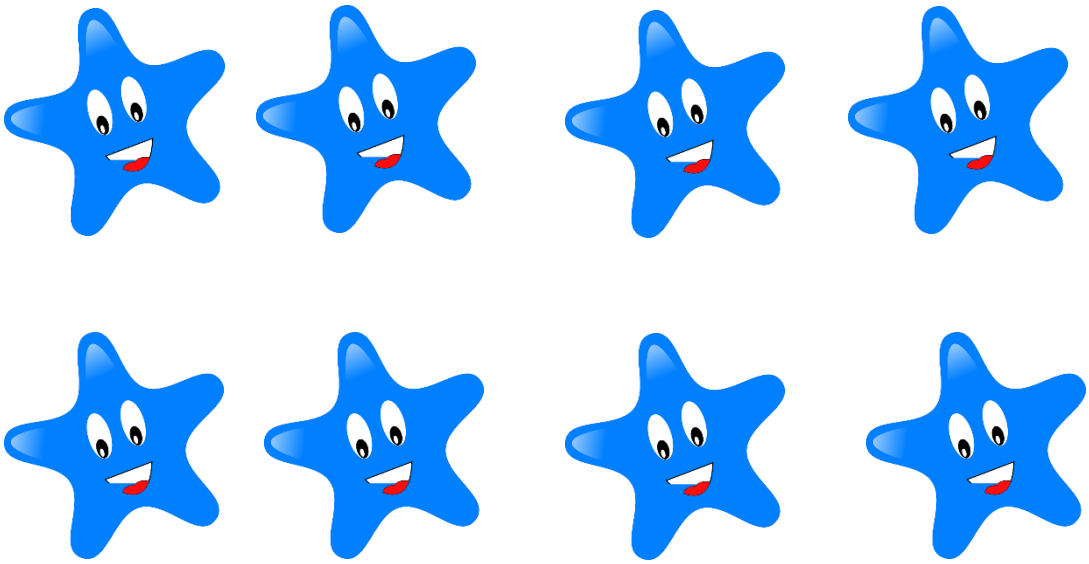

Vježbaj napisati broj OSAM, **podebljavajući** točkice.

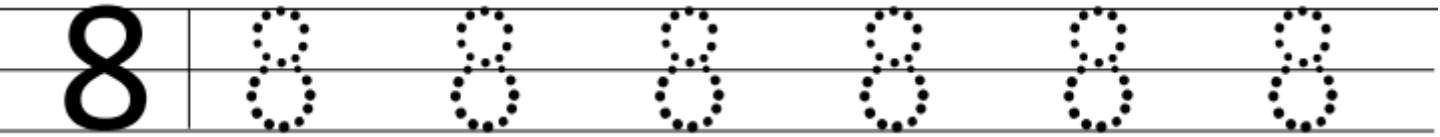

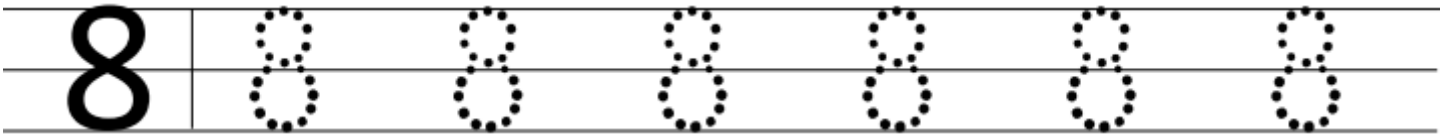