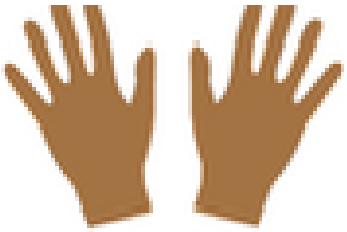

BROJ: 10

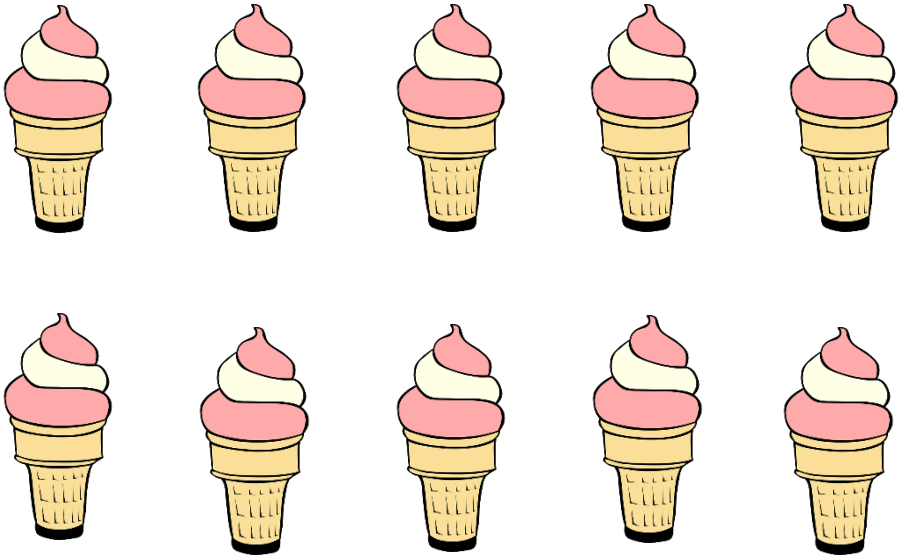

Izbroji koliko ima sladoleda.

Vježbaj napisati broj DESET, **podebljavajući** točkice.

10 10 10 10 10

10 10 10 10 10