MATEMATIKA – Radni listovi

Učimo pisati brojeve do 10

Izvor: www.maligenijalci.com

Priredila: Monika Arsenović

ZAGREB, 2015.

BROJ: 1

Izbroji koliko ima jabuka.

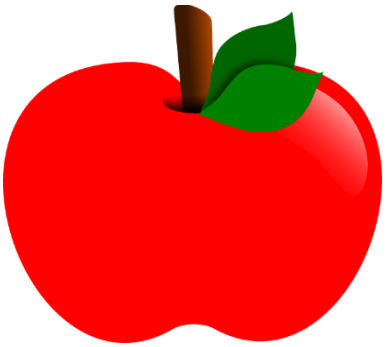

Vježbaj napisati broj jedan, **podebljavajući** točkice.

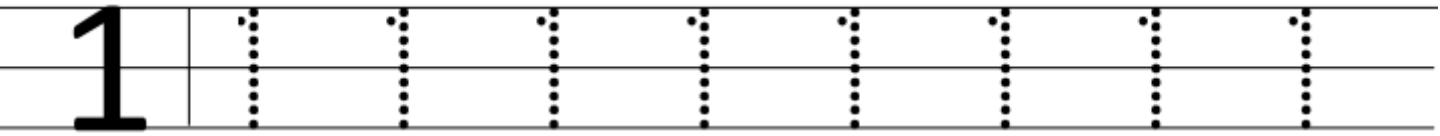

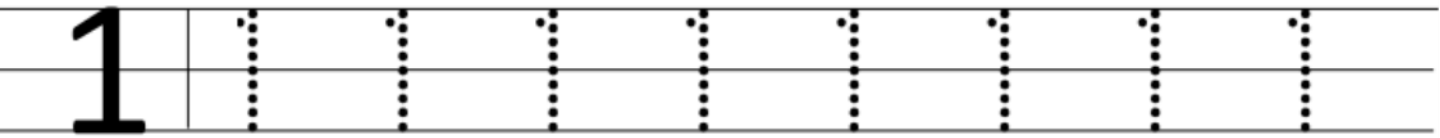

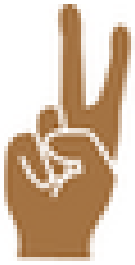

BROJ: 2

Izbroji koliko ima bubamara.

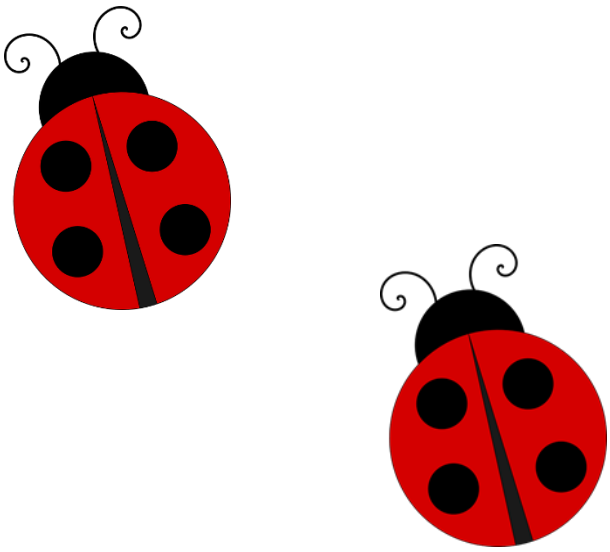

Vježbaj napisati broj DVA, **podebljavajući** točkice.

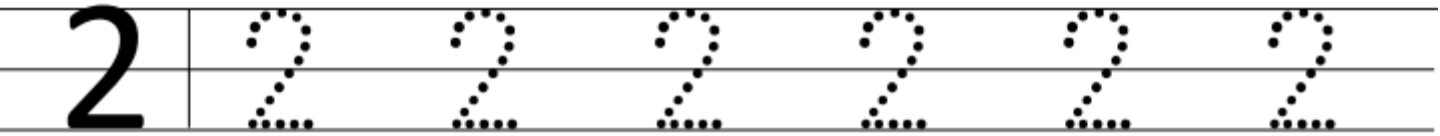

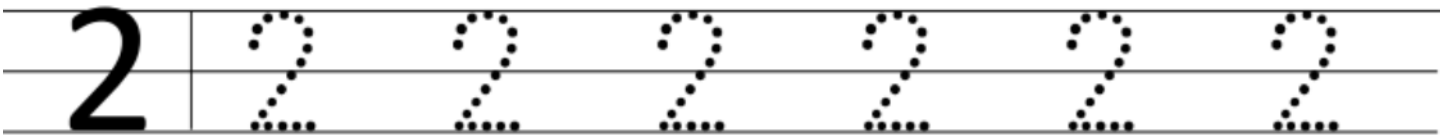

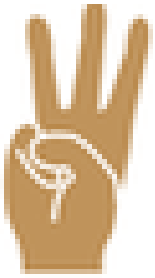

BROJ: 3

Izbroji koliko ima patkica.

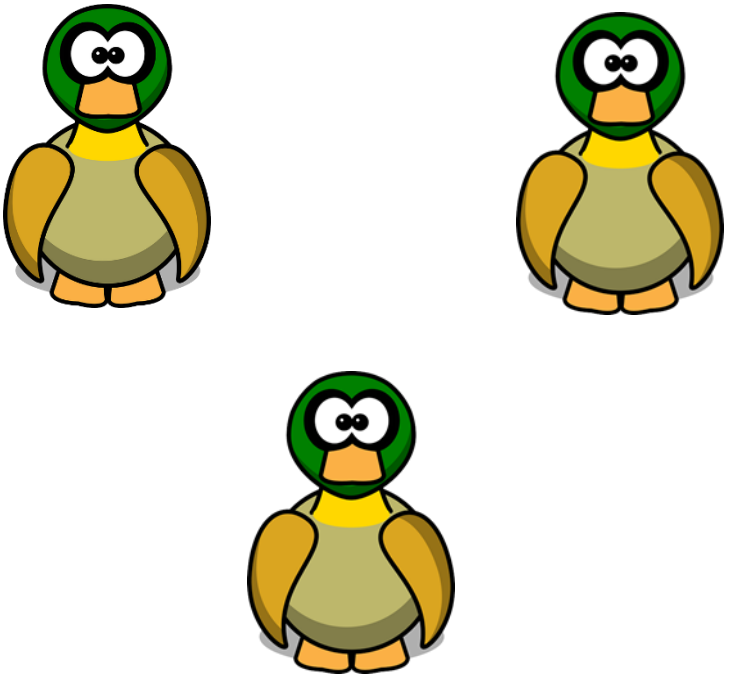

Vježbaj napisati broj TRI, **podebljavajući** točkice.

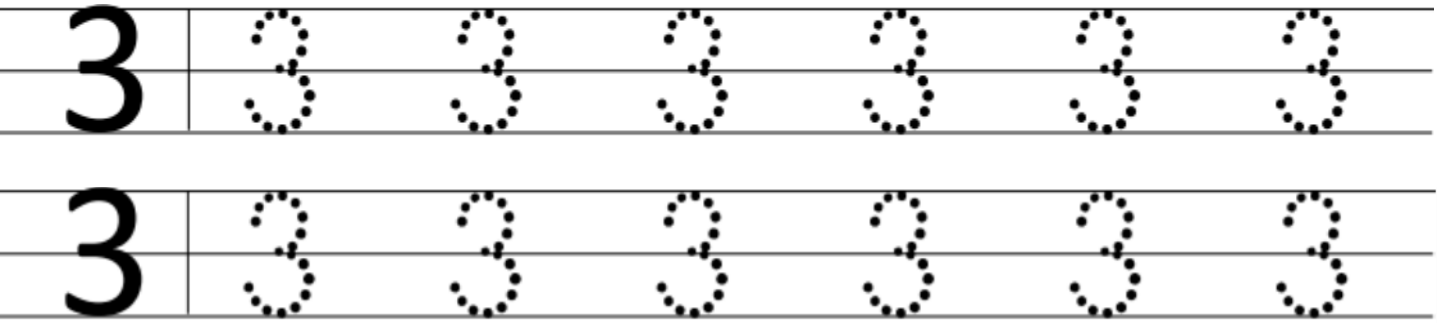

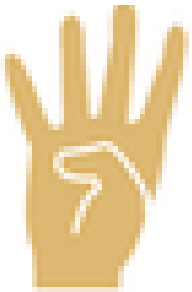

BROJ: 4

Izbroji koliko ima srca.

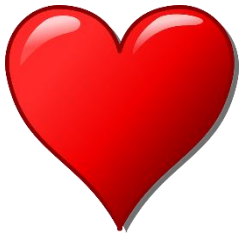
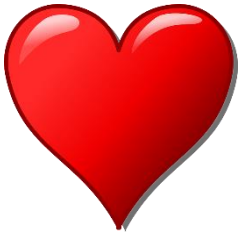
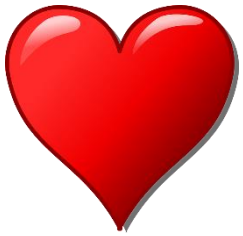
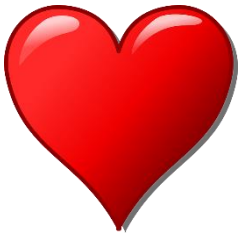

Vježbaj napisati broj ČETIRI, **podebljavajući** točkice.

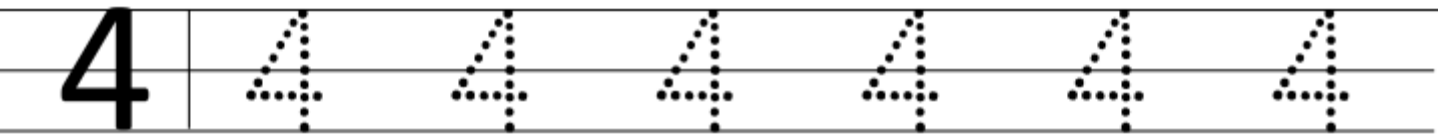

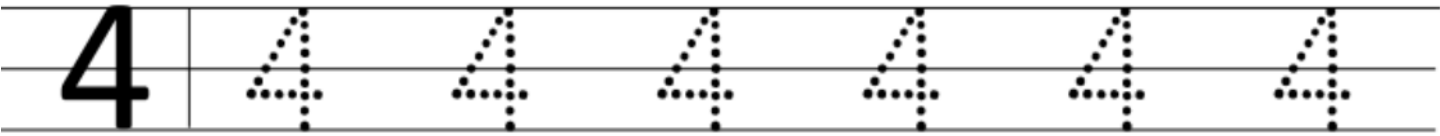

BROJ: 5

Izbroji koliko ima sunca.

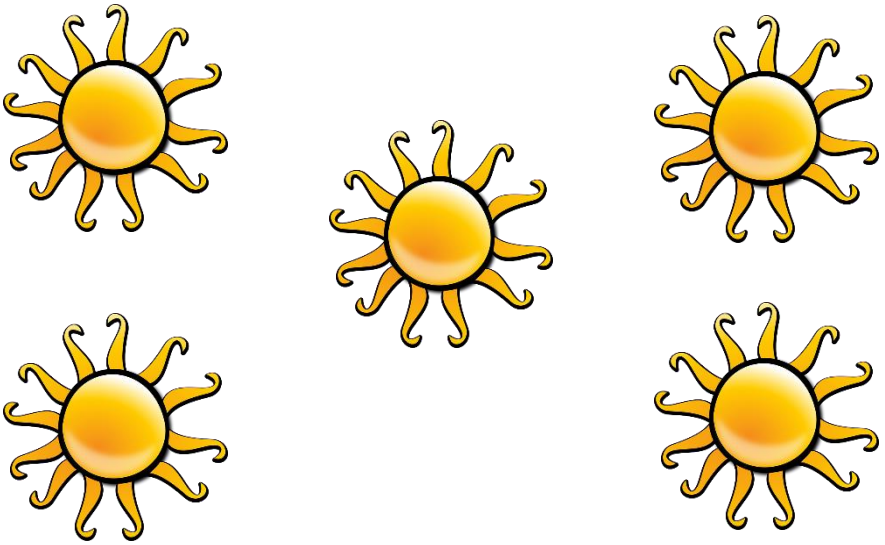

Vježbaj napisati broj PET, **podebljavajući** točkice.

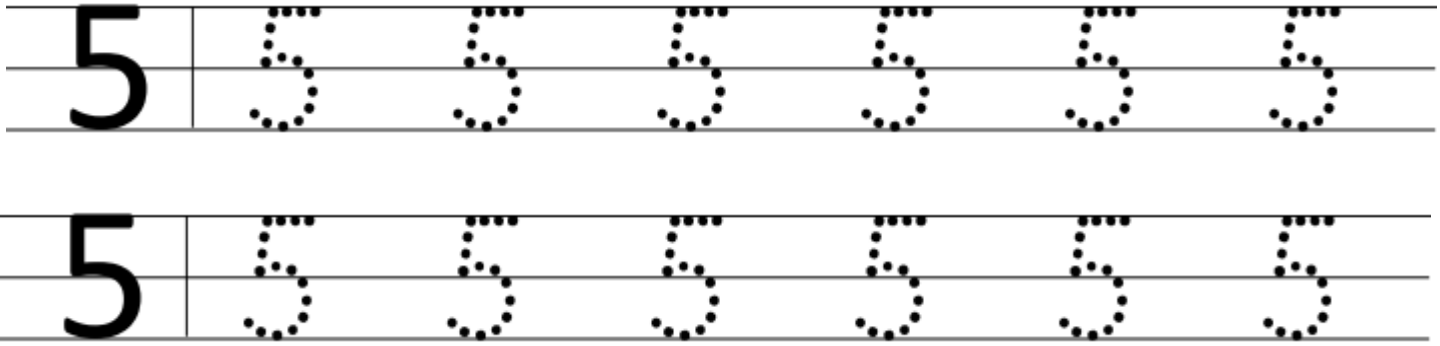

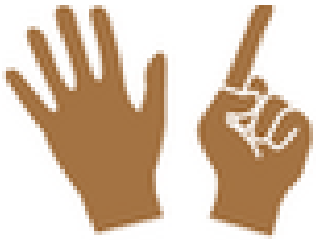

BROJ: 6

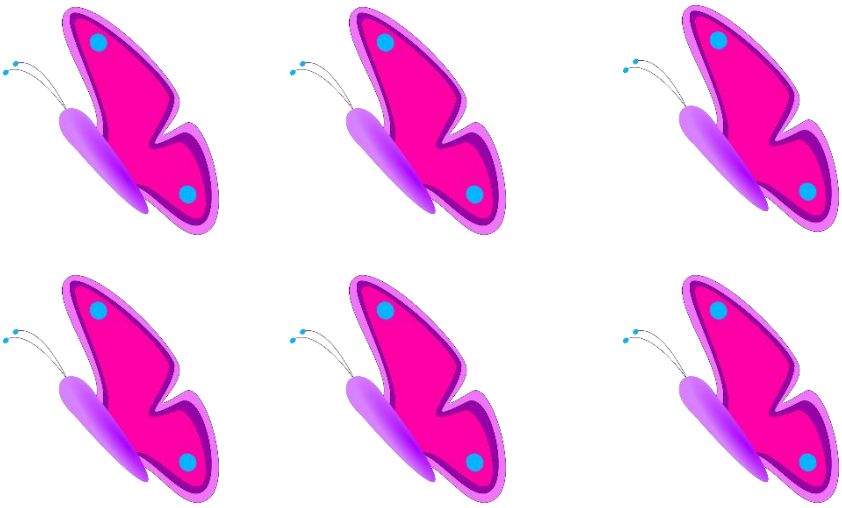

Izbroji koliko ima leptira.

Vježbaj napisati broj ŠEST, **podebljavajući** točkice.

6

6

6

6

6

6

6

6

6

6

6

6

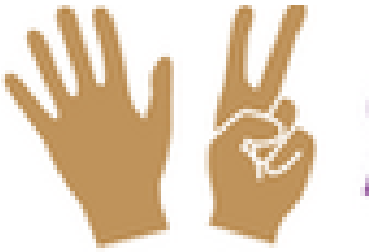

BROJ: 7

Izbroji koliko ima kornjača.

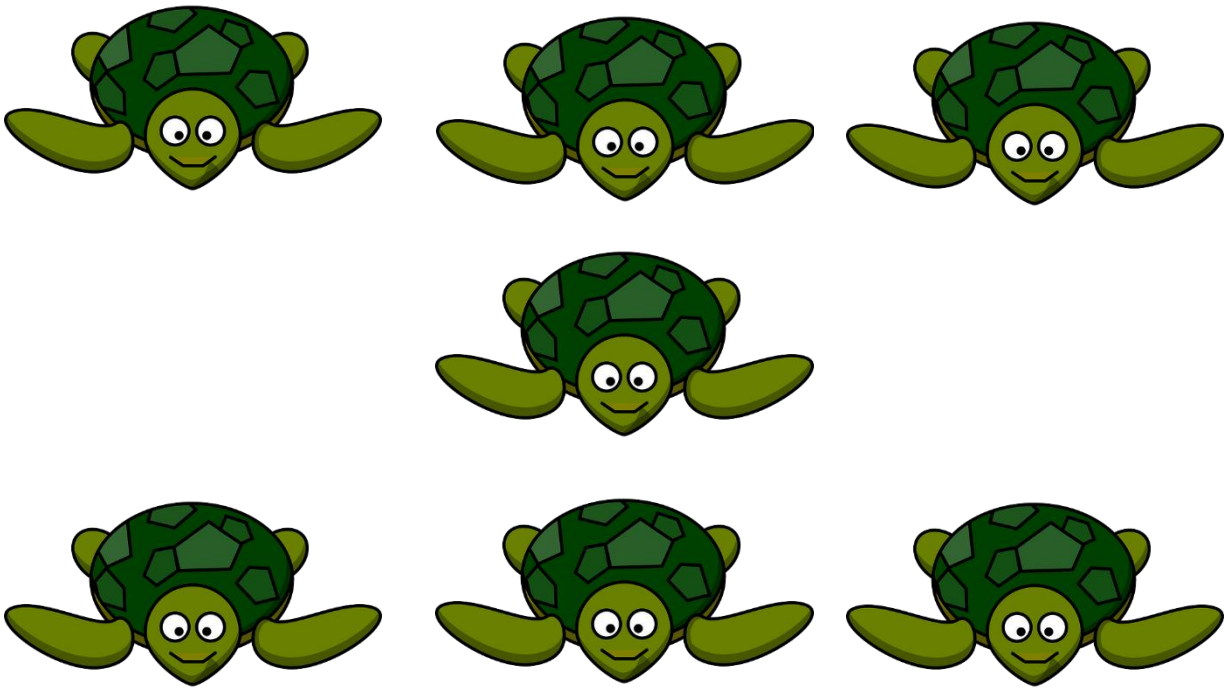

Vježbaj napisati broj SEDAM, **podebljavajući** točkice.

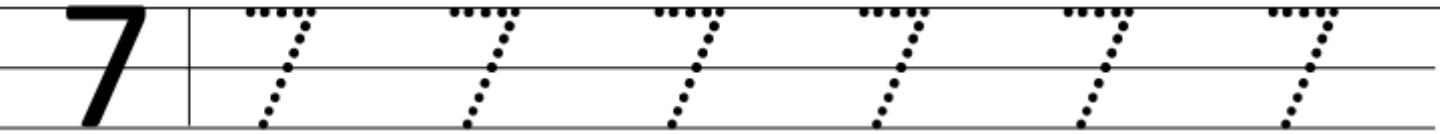

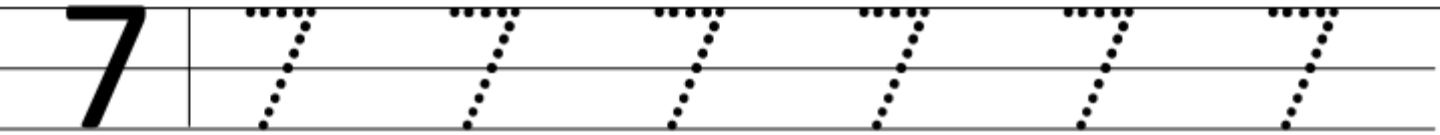

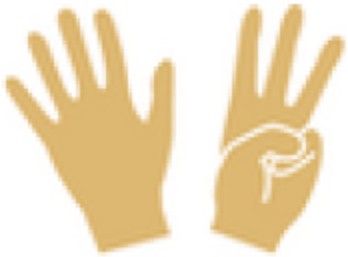

BROJ: 8

Izbroji koliko ima zvijezda.

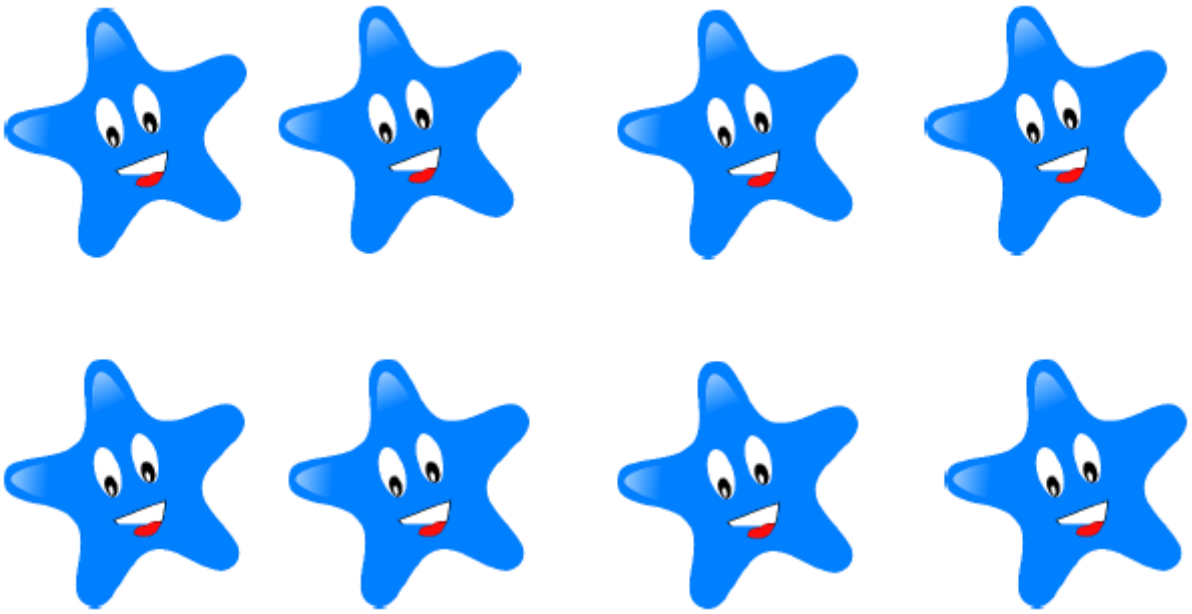

Vježbaj napisati broj OSAM, **podebljavajući** točkice.

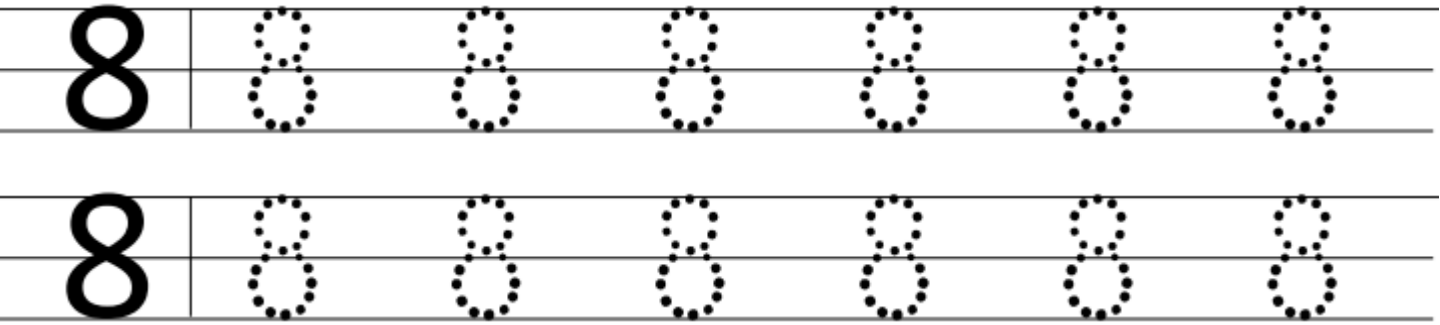

BROJ: 9

Izbroji koliko ima ovčica.

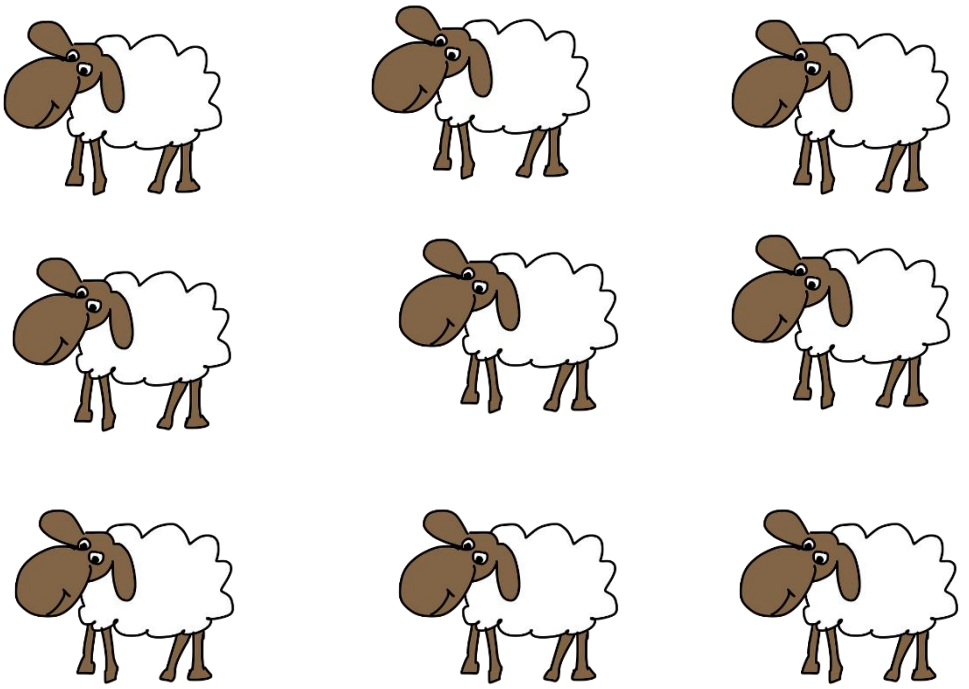

Vježbaj napisati broj DEVET, **podebljavajući** točkice.

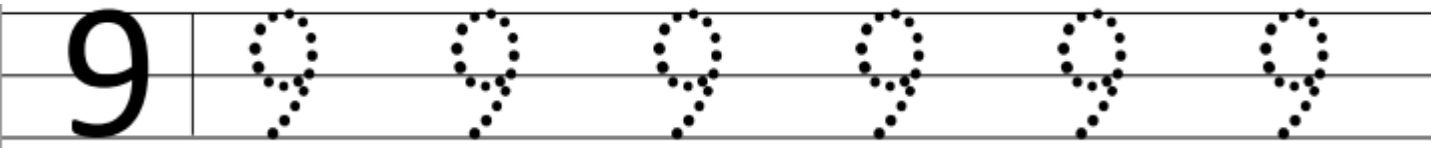

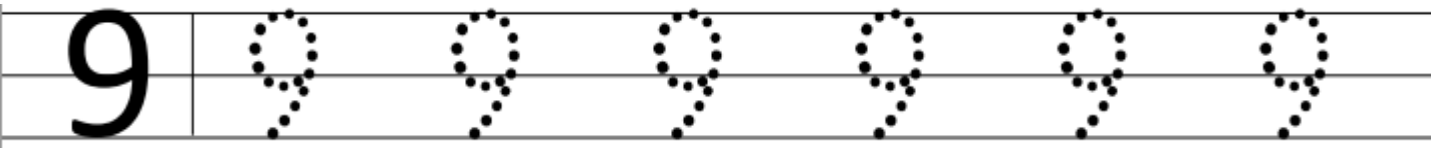

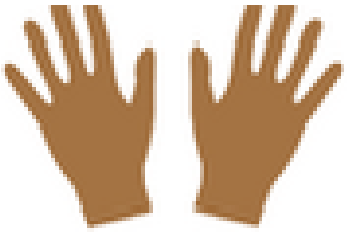

BROJ: 10

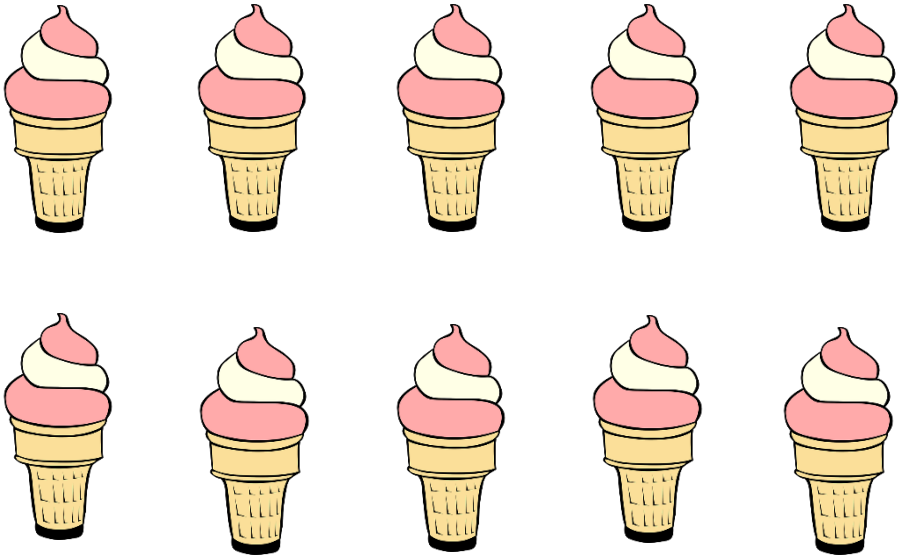

Izbroji koliko ima sladoleda.

Vježbaj napisati broj DESET, **podebljavajući** točkice.

10 10 10 10 10

10 10 10 10 10