Radni listovi: učim brojati

Izbroji koliko ima objekata u svakoj kocki i napiši točan odgovor ispod svake slike.

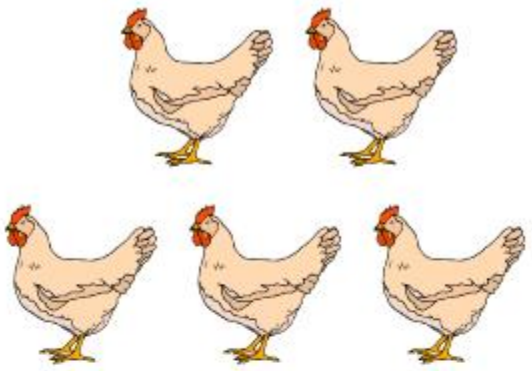

_____

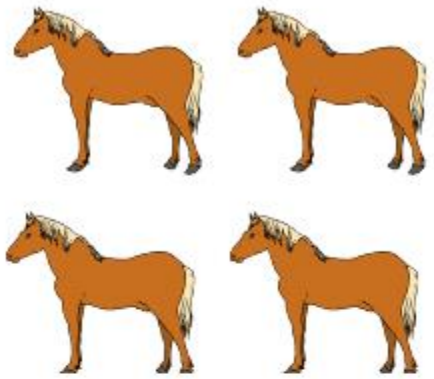

_____

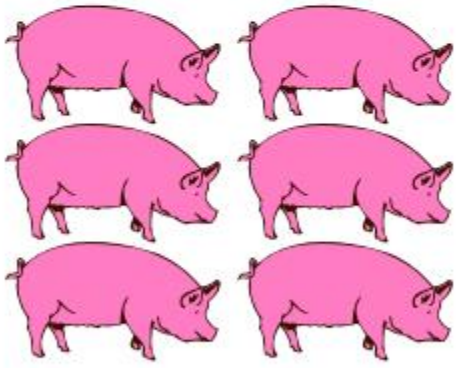

_____

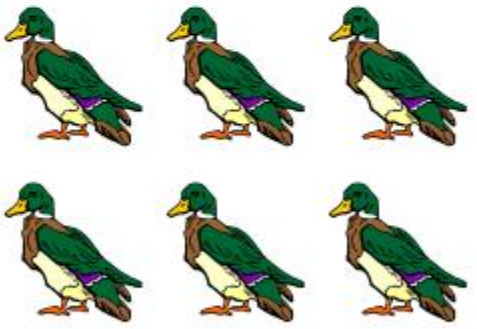

_____